Riddle NAME: _____

Algebra 2

Solving Quadratic Equations by Graphing

Graph the following quadratics, then write the solutions to the equation. (Remember there have to be 2 solutions!)

1.

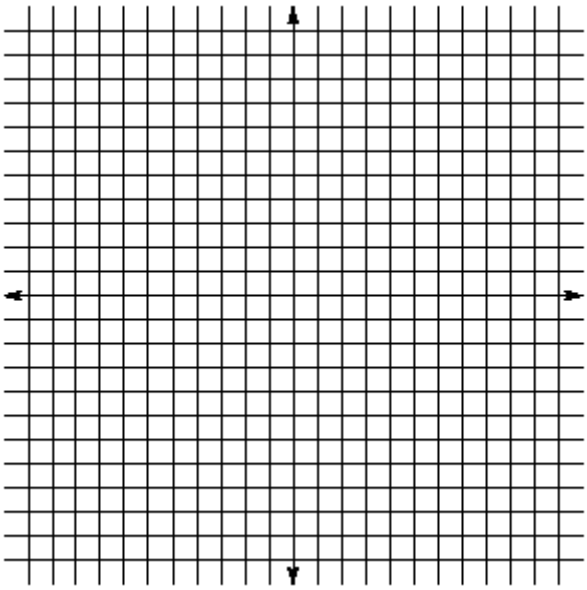

$x^2 + 3 = 0$

2.

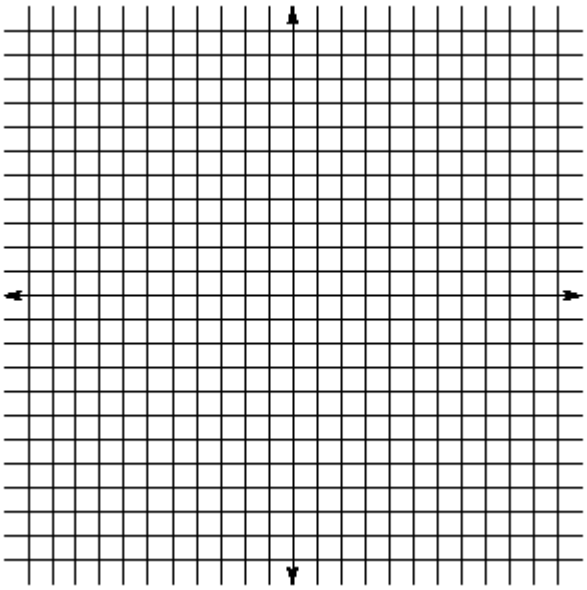

$(x - 4)^2 = 0$

3.

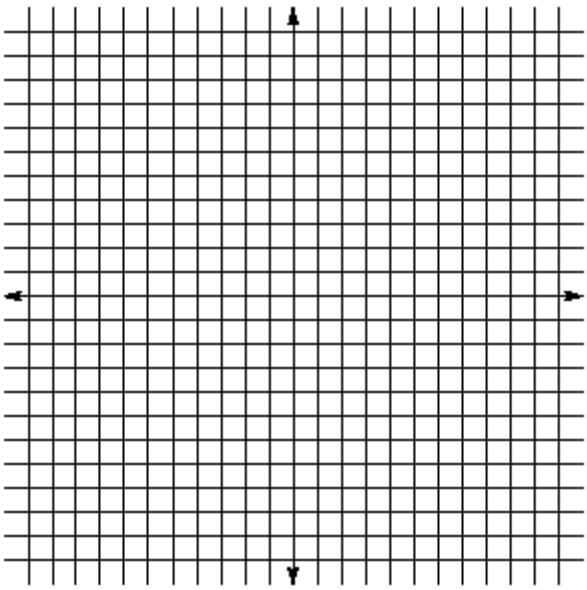

$-x^2 + 4 = 0$

4.

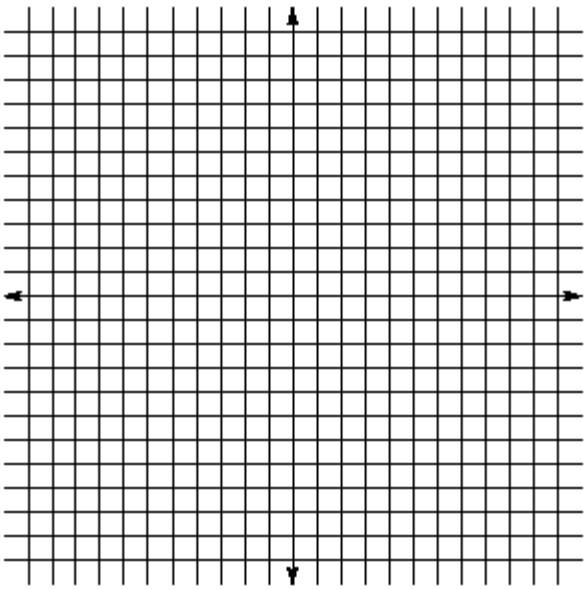

$(x + 2)^2 - 1 = 0$